HOLIDAYVILLE'S LUCKY EASTER SURPRISE
COLORING & ACTIVITY BOOK

MYND MATTERS

# What's Happening in Holidayville?

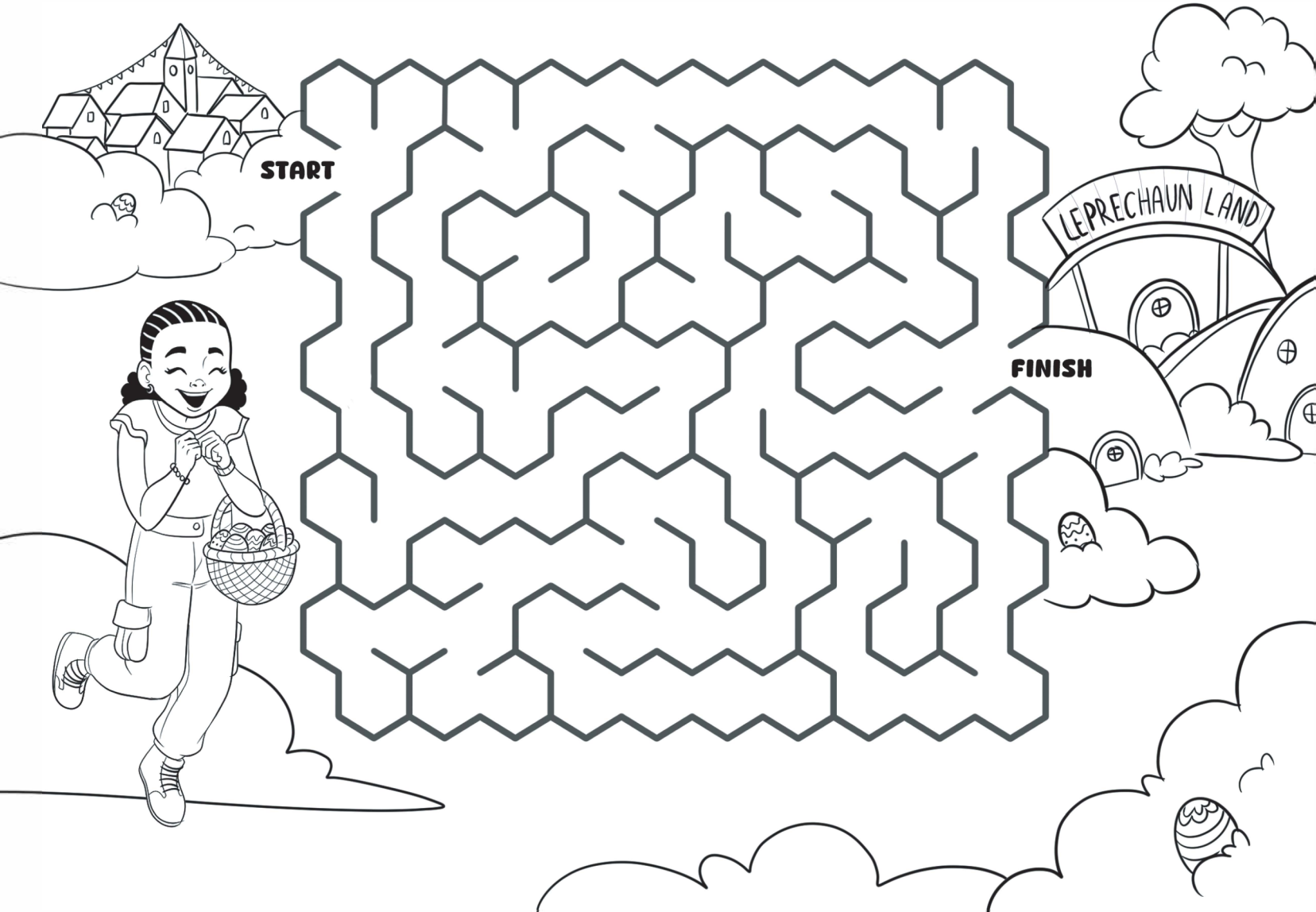

*Directions: Trace the map of Imani, Kayla and Chase's journey through Holidayville.*

HOLIDAYVILLE'S LUCKY EASTER SURPRISE
COLORING & ACTIVITY BOOK

MYND MATTERS

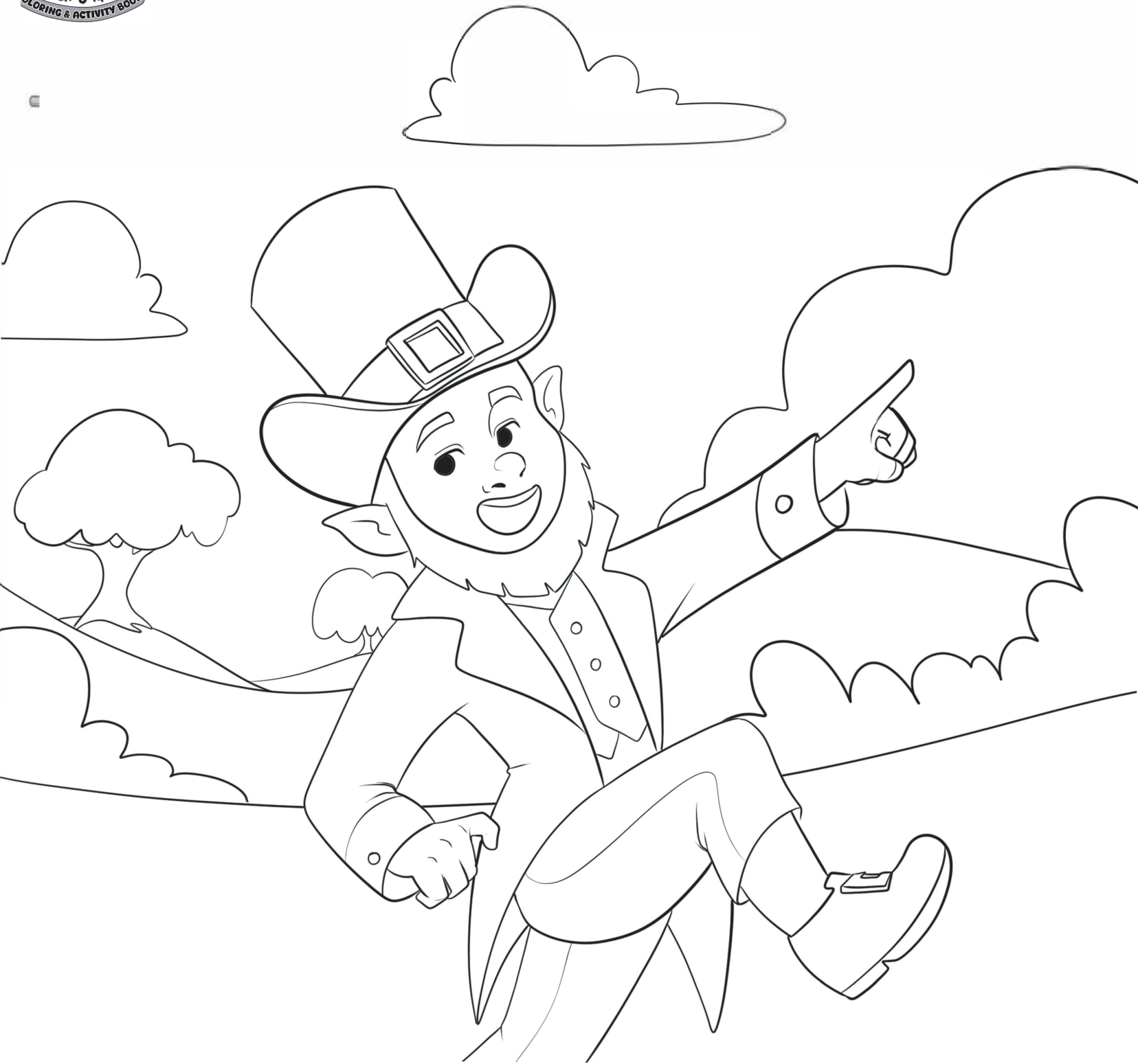

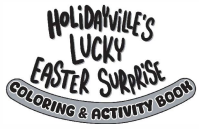


# Order Up!

MYND MATTERS

*Directions: Put the words in alphabetical order.*

| | |
|---|---|
| Lucky | 1. _____ |
| Chase | 2. _____ |
| egg | 3. _____ |
| golden | 4. _____ |
| Easter | 5. _____ |
| leprechaun | 6. _____ |
| coin | 7. _____ |
| Kayla | 8. _____ |
| prize | 9. _____ |
| Holidayville | 10. _____ |
| Imani | 11. _____ |

MYND MATTERS

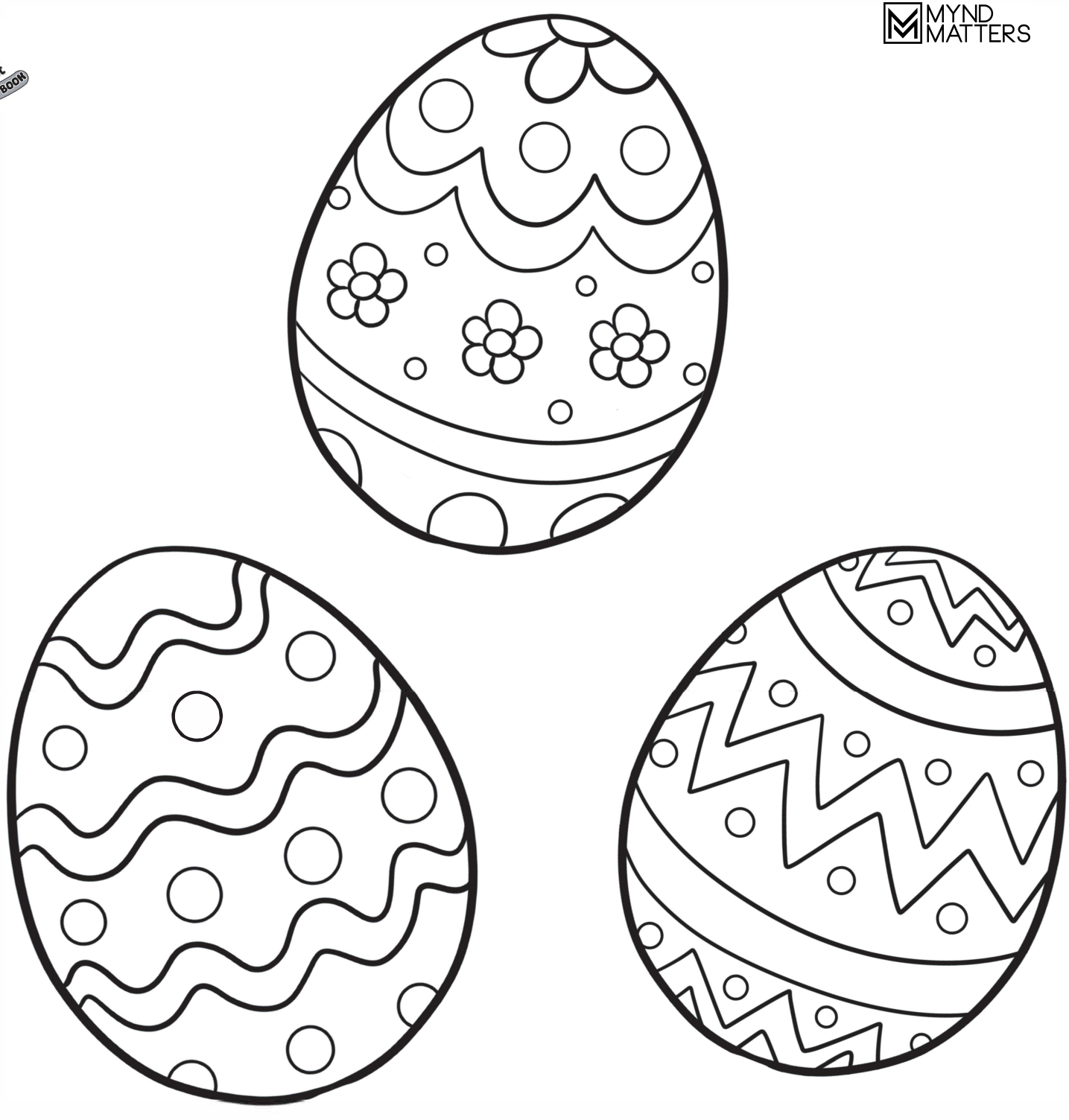

HOLIDAYVILLE'S LUCKY EASTER SURPRISE
COLORING & ACTIVITY BOOK

MYND MATTERS

# Math Mix-Up

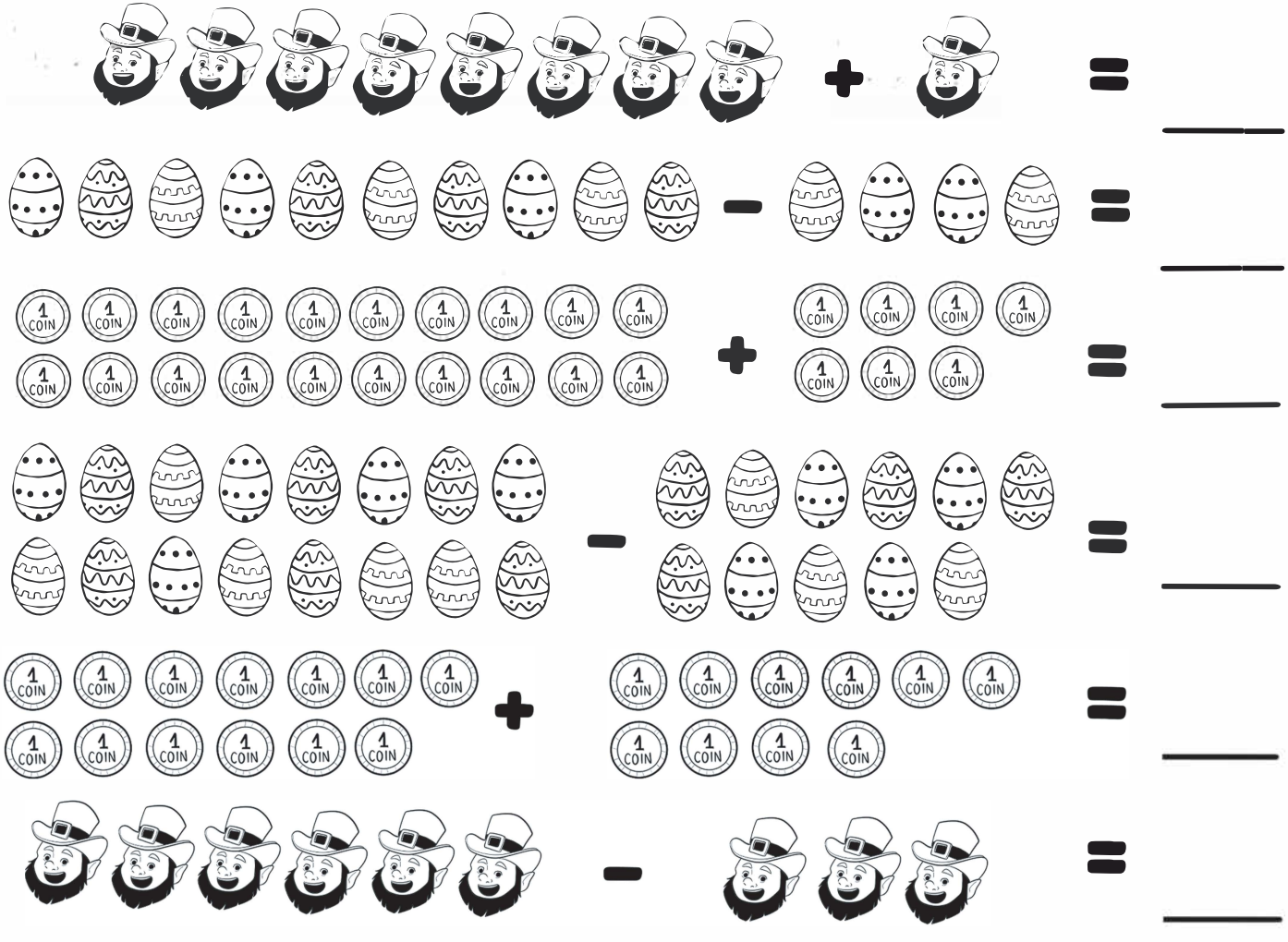

*Directions: Solve each addition and subtraction equation.*